Name .....

Doubles

Colour the pictures for the pairs that are doubles. Write all the totals.

1.

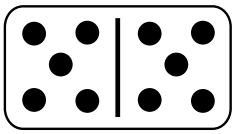

5 + 5 = ☐

2.

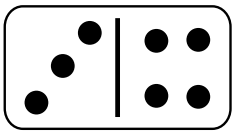

3 + 4 = ☐

3.

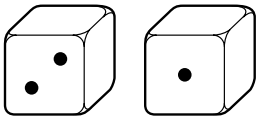

2 + 1 = ☐

4.

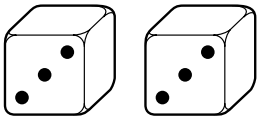

3 + 3 = ☐

5.

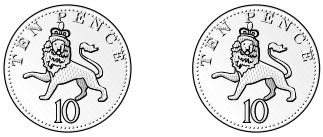

10 + 10 = ☐

6.

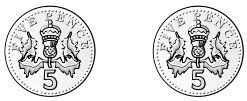

5 + 5 = ☐

7.

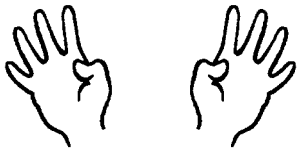

4 + 4 = ☐

8.

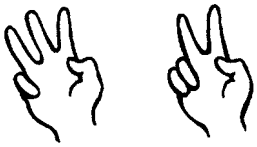

3 + 2 = ☐

9.

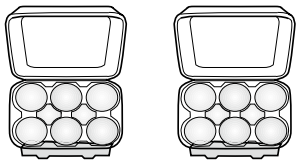

6 + 6 = ☐

10.

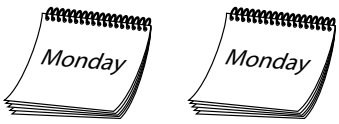

7 + 7 = ☐

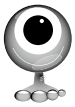

I can use doubles and near-doubles to add numbers

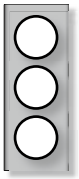

Heinemann Active Maths First Level Exploring Number PPM © Pearson Education Limited 2010