Fishy codes

Find out what the two fish are called.

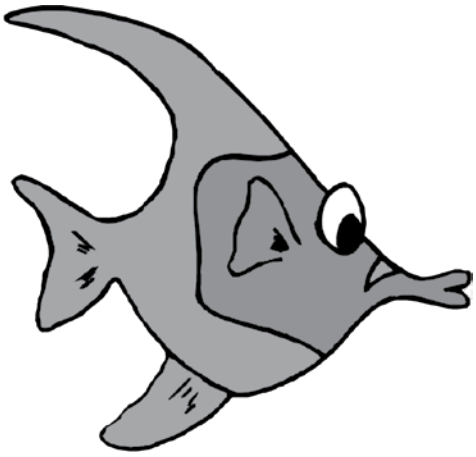

A5 B4 E1 D2 D3

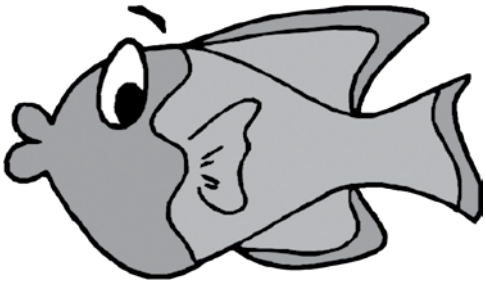

A5 D2 D4 B2 B2 C3 D4

5	F	X	B	F	U
4	Z	L	G	E	P
3	O	S	I	A	L
2	F	D	C	R	M
1	V	A	D	E	O
	A	B	C	D	E

Now make up a name using the letters in the grid.

Can you turn it into code for a friend to work out?

© BEAM Education www.beam.co.uk